National Numeracy Tests

REASONING

6ER15

First name _____

Last name _____

School _____

Class _____

Date of birth ◯◯ ◯◯ ◯◯◯◯

Date of test ◯◯ 0 5 2 0 1 5

Total score ◯ (maximum 20)

128953

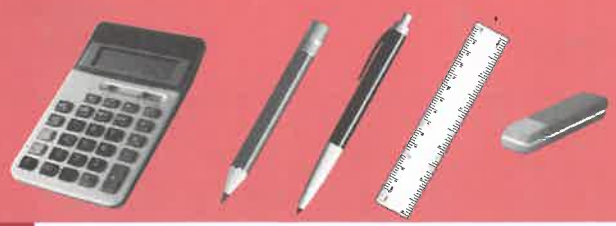

Llywodraeth Cymru
Welsh Government

1

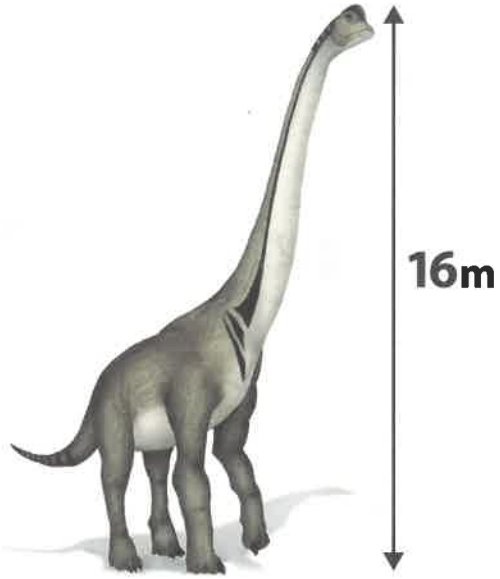

The Ultrasaurus was **16m** high.

Use the information on the next page.

Could the Ultrasaurus see into Kayne's bedroom?

Show calculations to explain how you know.

5m

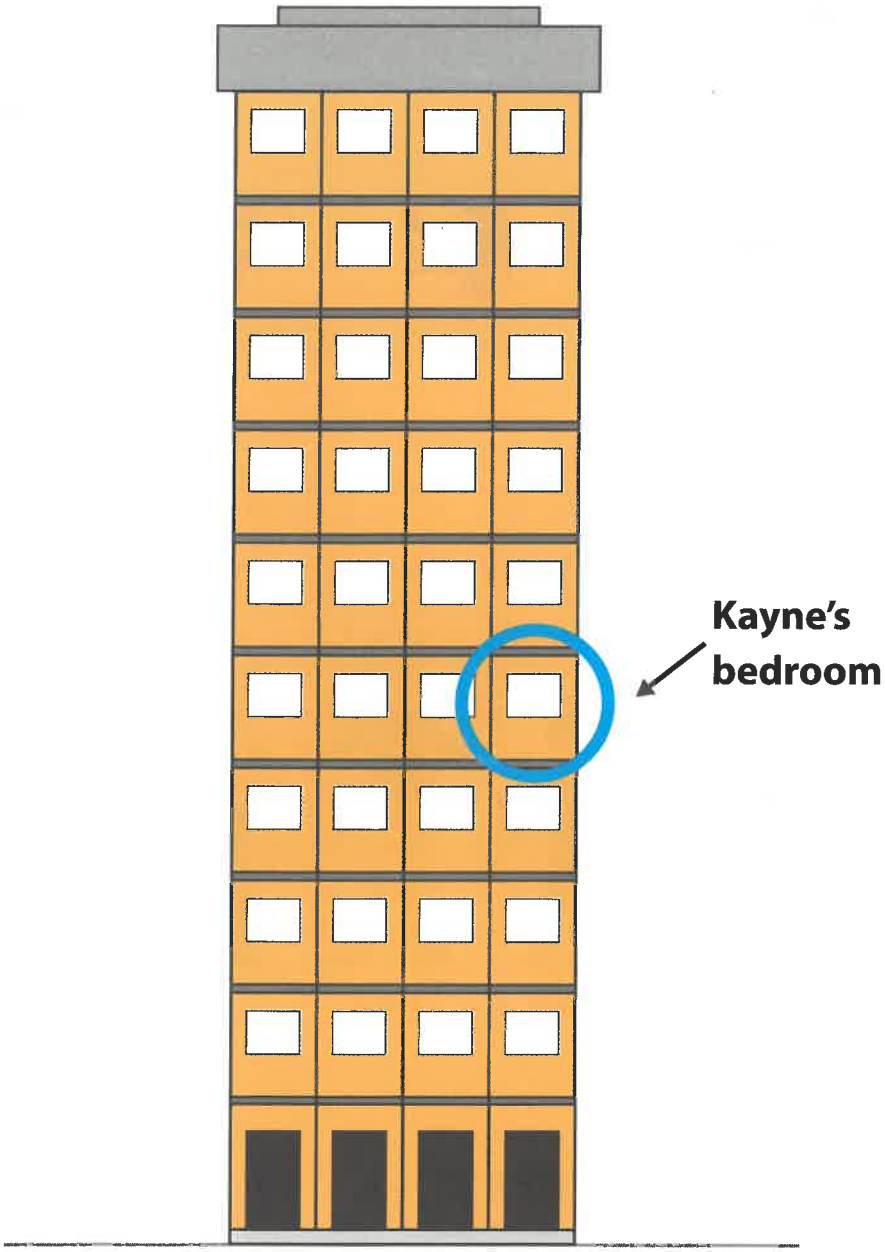

Ground floor

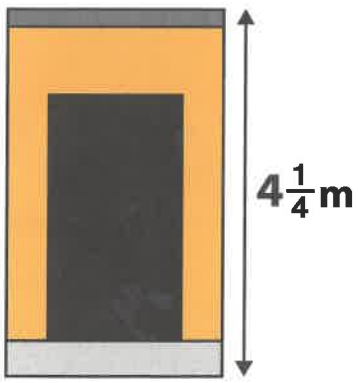

Other floors

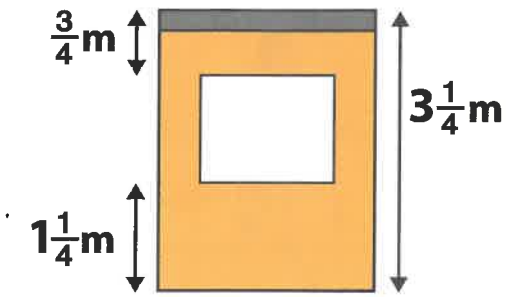

TOTAL 5m

2 Work out how many **even numbers** there are between **1** and **81**

2m

3

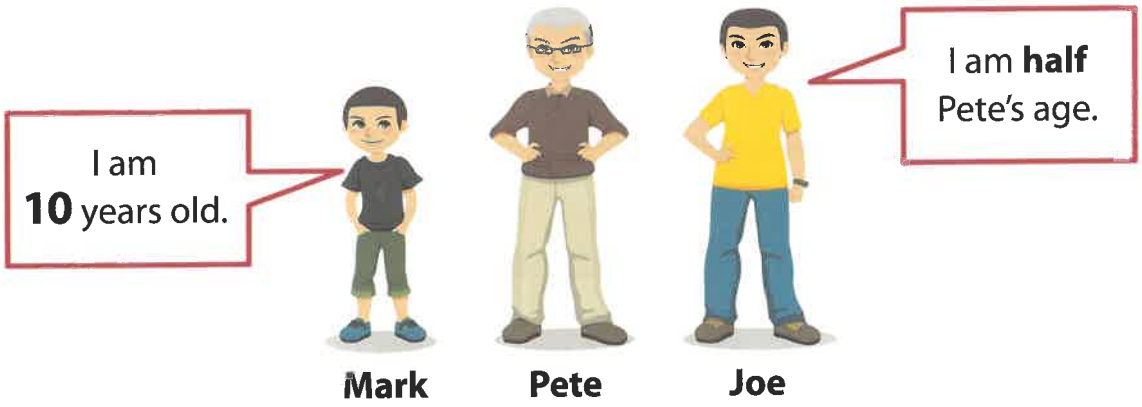

The **total** of their ages is **100**

How old is **Pete**?

years old

2m

4

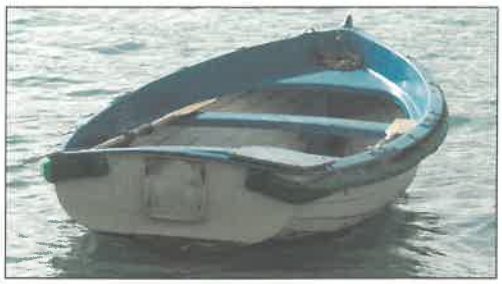

Boats for hire

Small boat, for **four** people	Big boat, for **six** people
£11.50	**£14.50**
for one hour	for one hour

A group of **twelve** people wants to hire boats for one hour.

How much **more** will they pay for the small boats than the big boats?

£ more

4m

TOTAL

8m

5

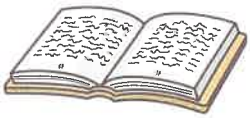

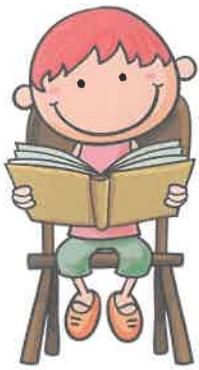

Ellie's book is open at a double page.

The two page numbers add to **61**

What will the page numbers on the **next** double page add to?

1m

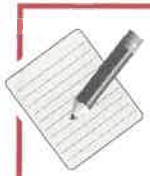

How do you know that the page numbers on **all** double pages **must** add to an odd number?

2m

6

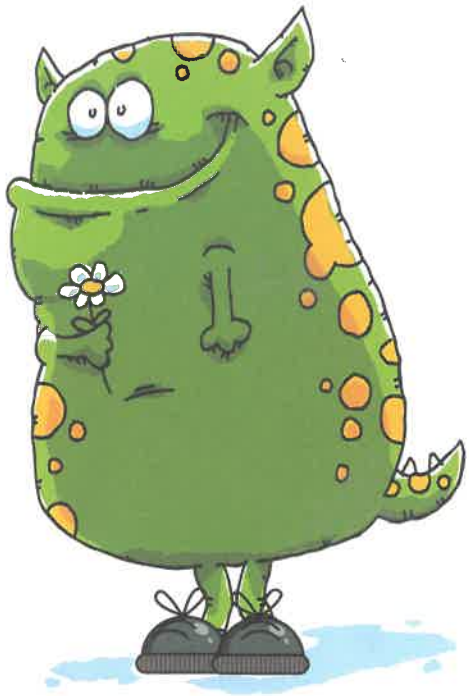

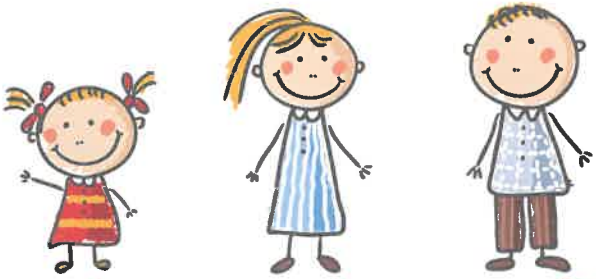

Length of foot **20.8 cm** Shoe size **1**	Length of foot **21.6 cm** Shoe size **2**	Length of foot **22.4 cm** Shoe size **3**

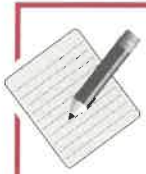

The length of the monster's foot is **46.4cm**.

What shoe size would he need?

Shoe size

4m

TOTAL

7m